Name: Answer Key

Date: _____

Pigeon Genetics

Student Worksheet

Answer the following. Use information from Pigeon Breeding: Genetics at Work on the Learn.Genetics website to learn more about each inherited characteristic.

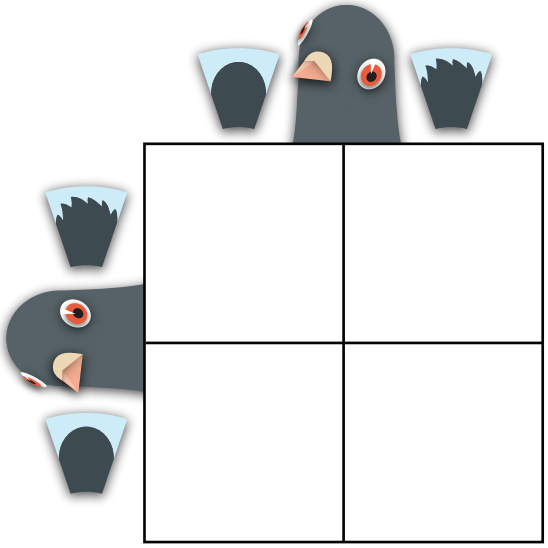

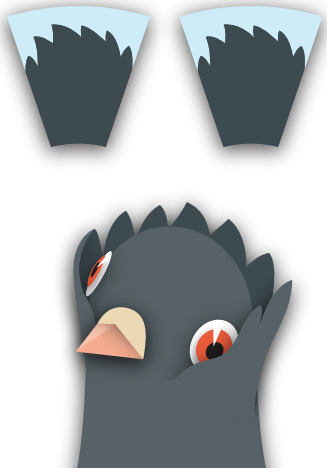

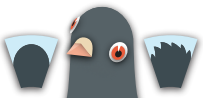

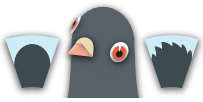

Crest

The crest characteristic in pigeons has two alleles: 'crest' and 'no crest'. 'crest' is recessive. Calculate the probability of the offspring of two heterozygous parents having a crest.

Using a Punnett Square:

Probability of offspring having a crest: 1/4

Using Math: Possible 'crest' alleles from father **X** possible 'crest' alleles from mother

$$\frac{1}{2} \times \frac{1}{2} = 1/4$$

© 2014 University of Utah

Name: Answer Key

Date: _____

Crest

Explain how the following work together to give a pigeon a crest using the following words: 'crest' alleles, protein (for a bonus include: nucleotide and amino acid sequence):

answers will vary

Foot Feathering

The Slipper characteristic is partially dominant, meaning what we see is the product of both alleles that are inherited.

The 'No Grouse' characteristic is dominant.

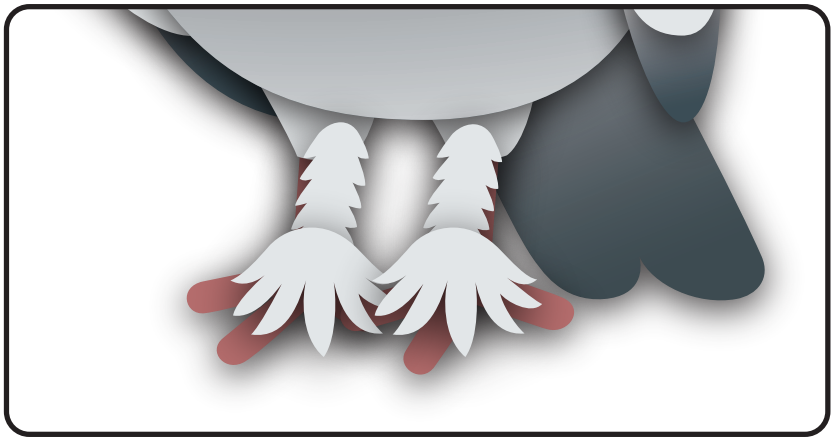

Draw the foot feathering you'd see on a pigeon with the 'slipper', 'no slipper' and 'grouse', 'no grouse' genotype.

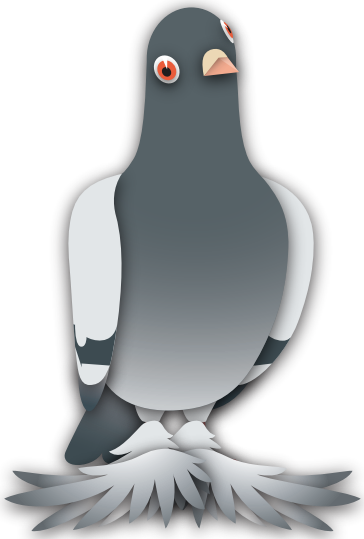

What is the genotype of the foot feathering seen here?

'slipper' , 'slipper'
'grouse' , 'grouse'

© 2014 University of Utah

Name: Answer Key

Date: _____

Wing Pattern

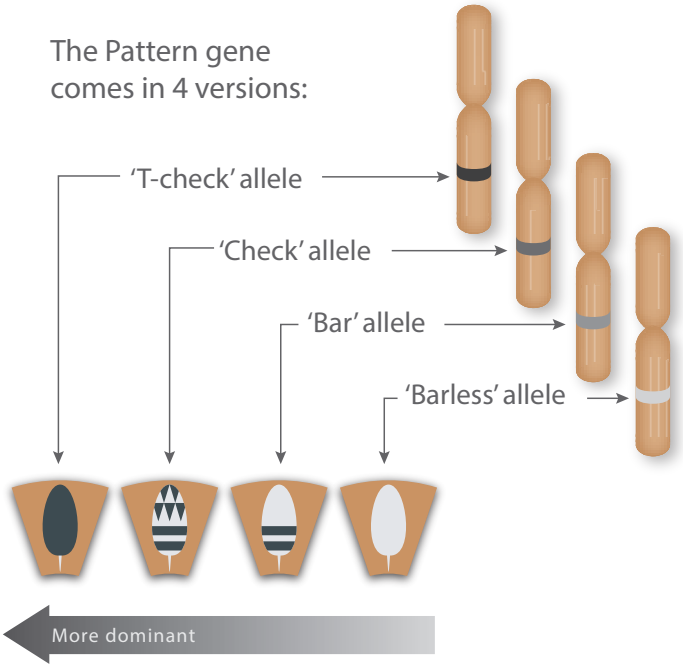

Wing pattern is determined by four alleles that follow a hierarchy of dominance.

Wing Pattern

Draw the correct phenotype for each genotype below.

Genotype	Phenotype
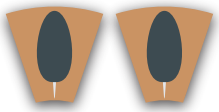	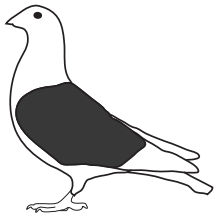
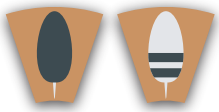	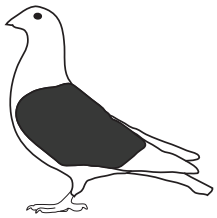
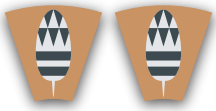	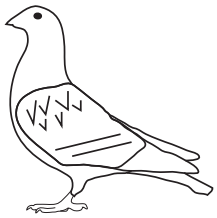

Genotype	Phenotype
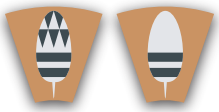	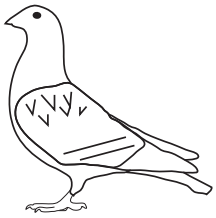
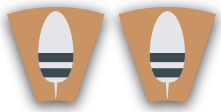	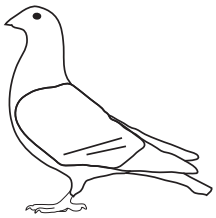
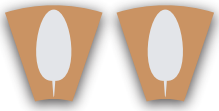	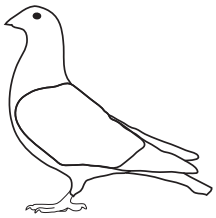

© 2014 University of Utah

Name: Answer Key

Date: _____

Color

Color is determined mainly by one gene on the sex chromosome Z. This is known as 'sex-linked."

In addition, Color alleles have a hierarchy of dominance. In order of most to least dominant they are: 'ash red,' 'blue,' 'brown'

Color

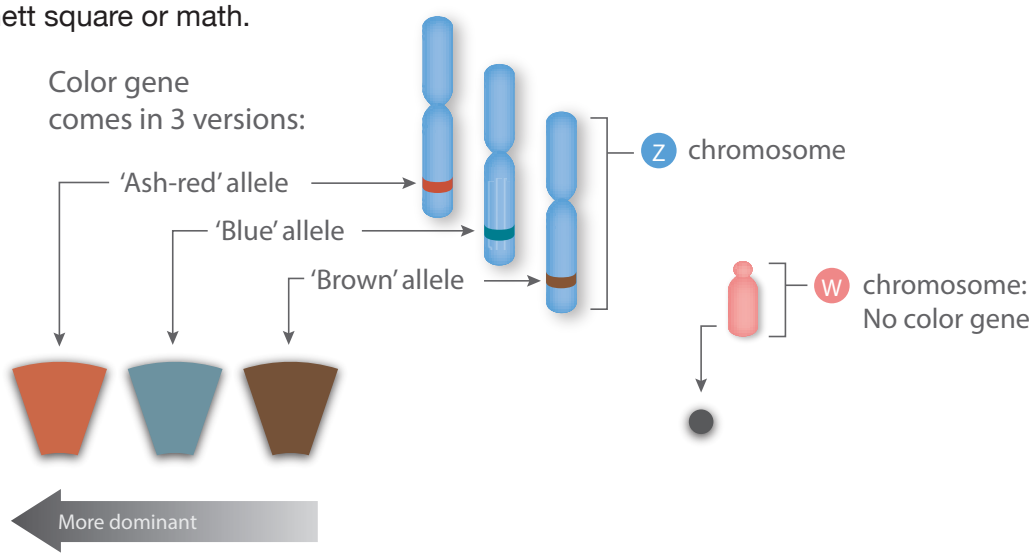

Calculate the probability of female offspring of the following cross **NOT** being red. Use a Punnett square or math.

Male — Z Z

Genotype	Phenotype
	Ash-red

Female — Z W

Genotype	Phenotype
	Ash-red

Probability is 1/4

© 2014 University of Utah

Name: Answer Key

Date: _____

Spread
Pigment distribution is determined by the Spread gene, the 'spread' allele being dominant to 'no spread'. The 'spread' allele masks underlying wing pattern, which is known as epistasis.

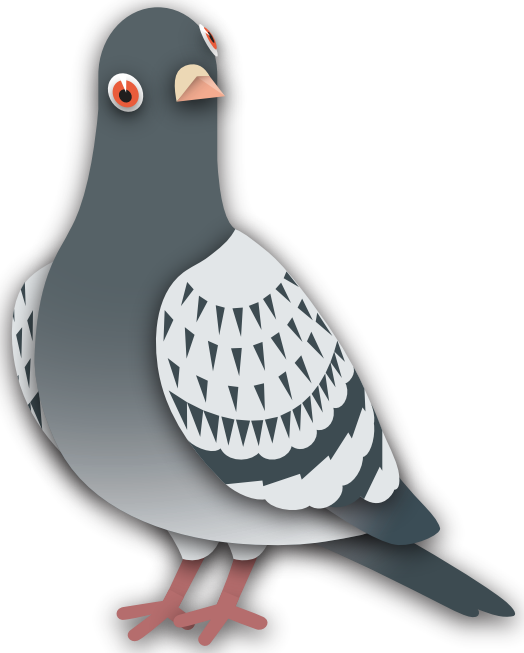

Circle the parental genotypes that could possibly produce the offspring shown:

Possible parental genotypes:

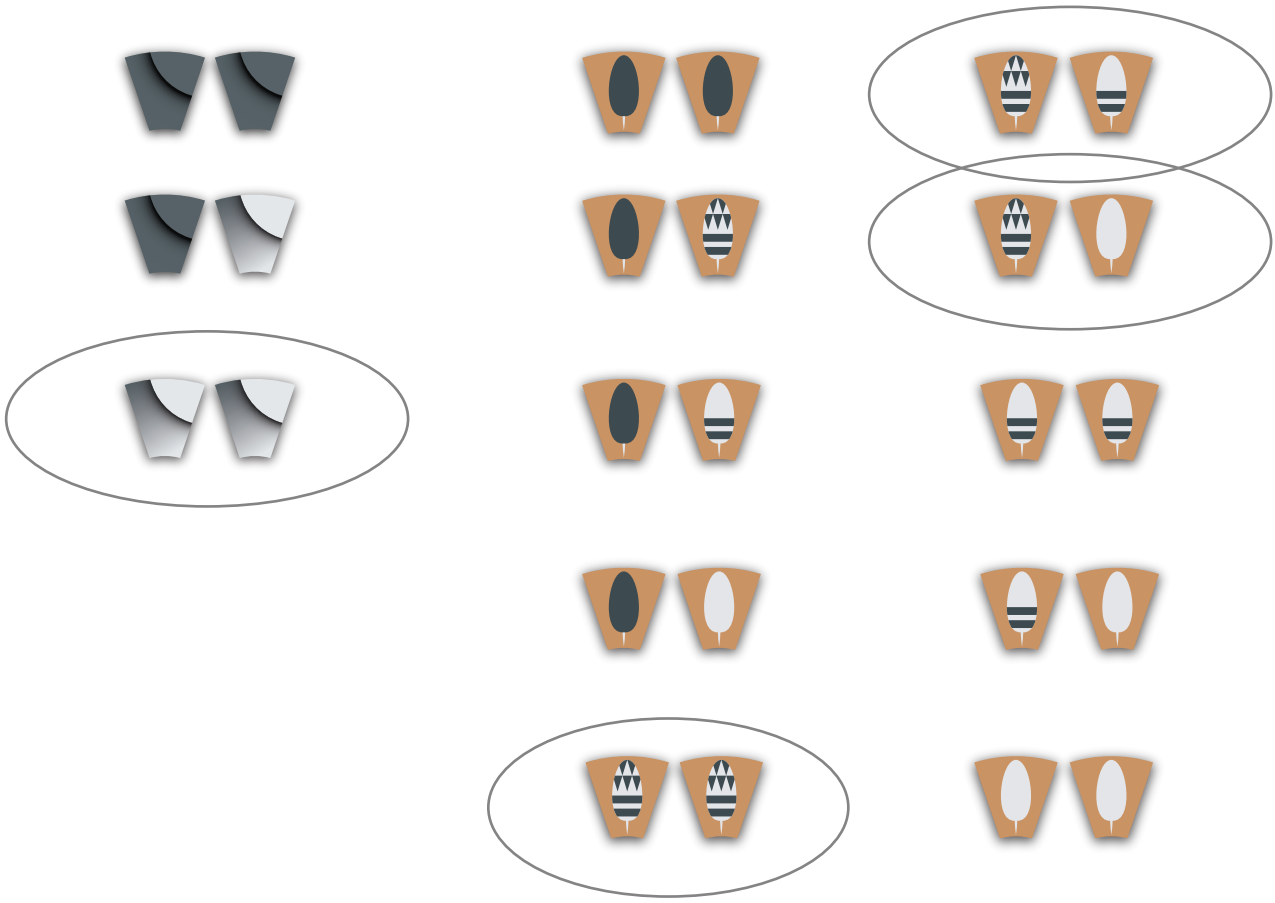

© 2014 University of Utah

Name: Answer Key

Date: _____

Recessive Red

The Recessive Red gene also determines feather color and is different from the Color gene. The recessive red characteristic is recessive (meaning two copies of the allele must be inherited) and epistatic to wing pattern.

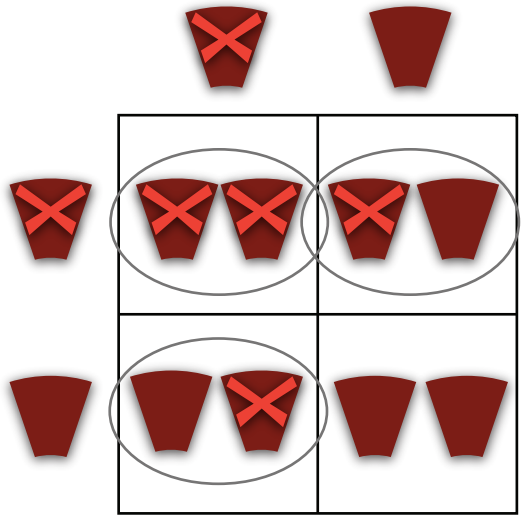

Calculate the probability that offspring from the following cross will show a wing pattern. Circle the genotypes that would show a wing pattern.

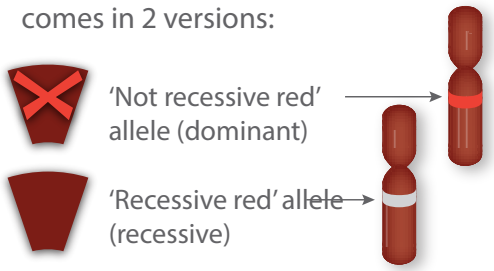

The Recessive Red gene comes in 2 versions:

Probability is 3/4

Dilute

The Dilute gene also influences color, making some pigeons a lighter shade of their inherited feather color. The Dilute gene is sex-linked, residing on the Z chromosome and has two alleles: 'dilute' and 'not dilute'.

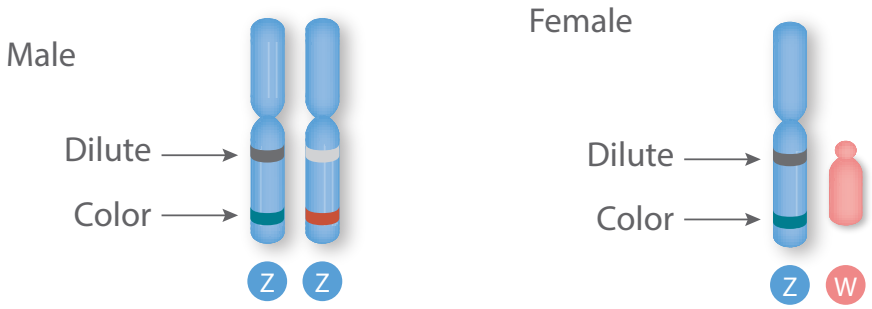

Calculate the probability of male offspring of the following cross being a lighter shade. Use a Punnett square or math.

Probability is 2/2 or 100%

© 2014 University of Utah